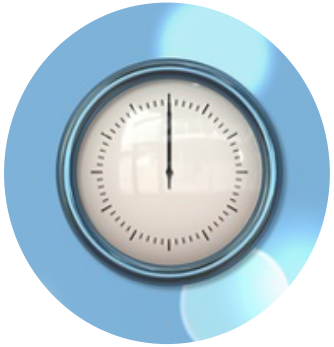

Telling the Time Half Past Worksheets

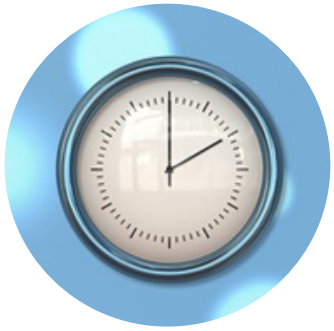

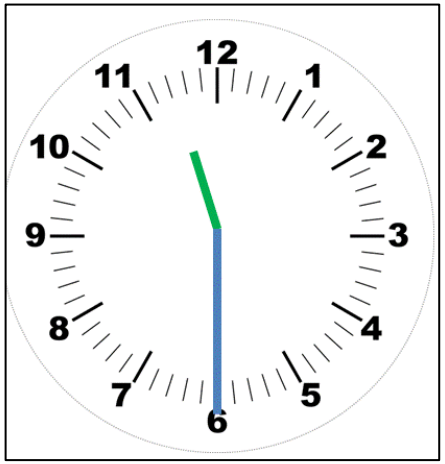

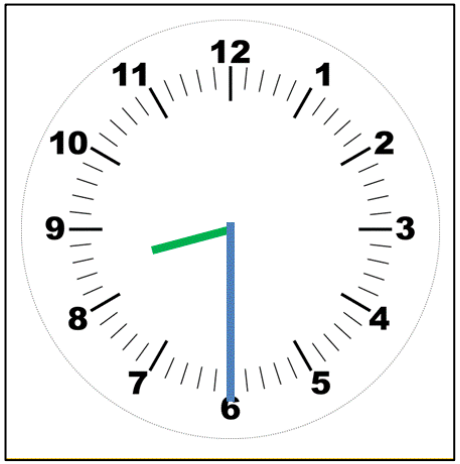

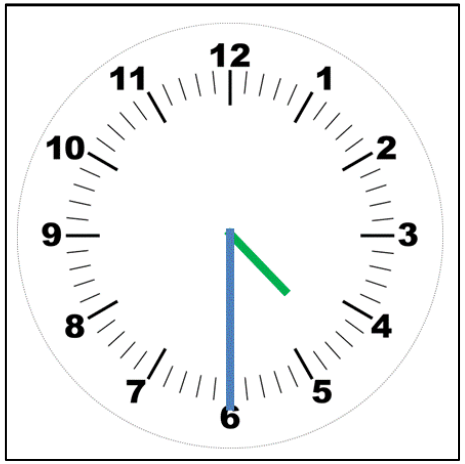

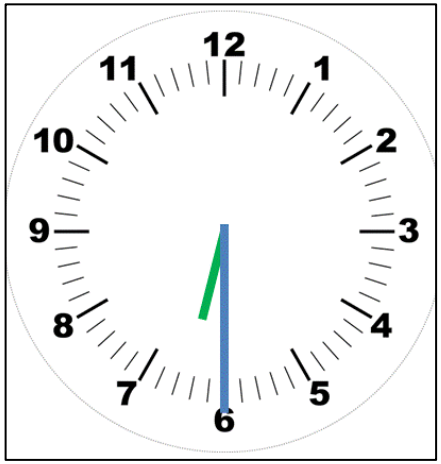

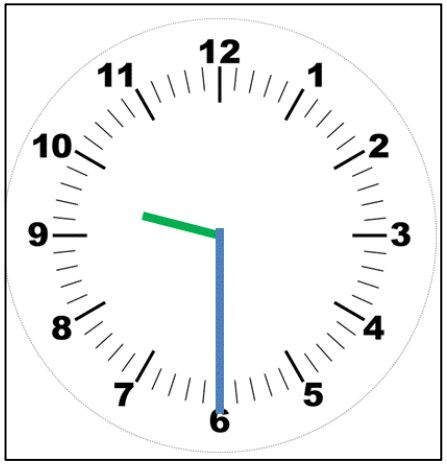

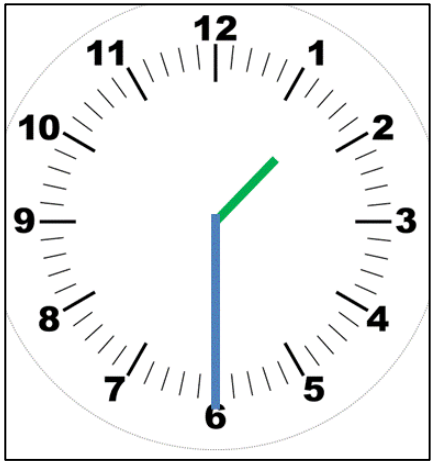

Can you match the clocks with the correct time?

half past 11

half past 6

half past 8

half past 1

half past 4

half past 9

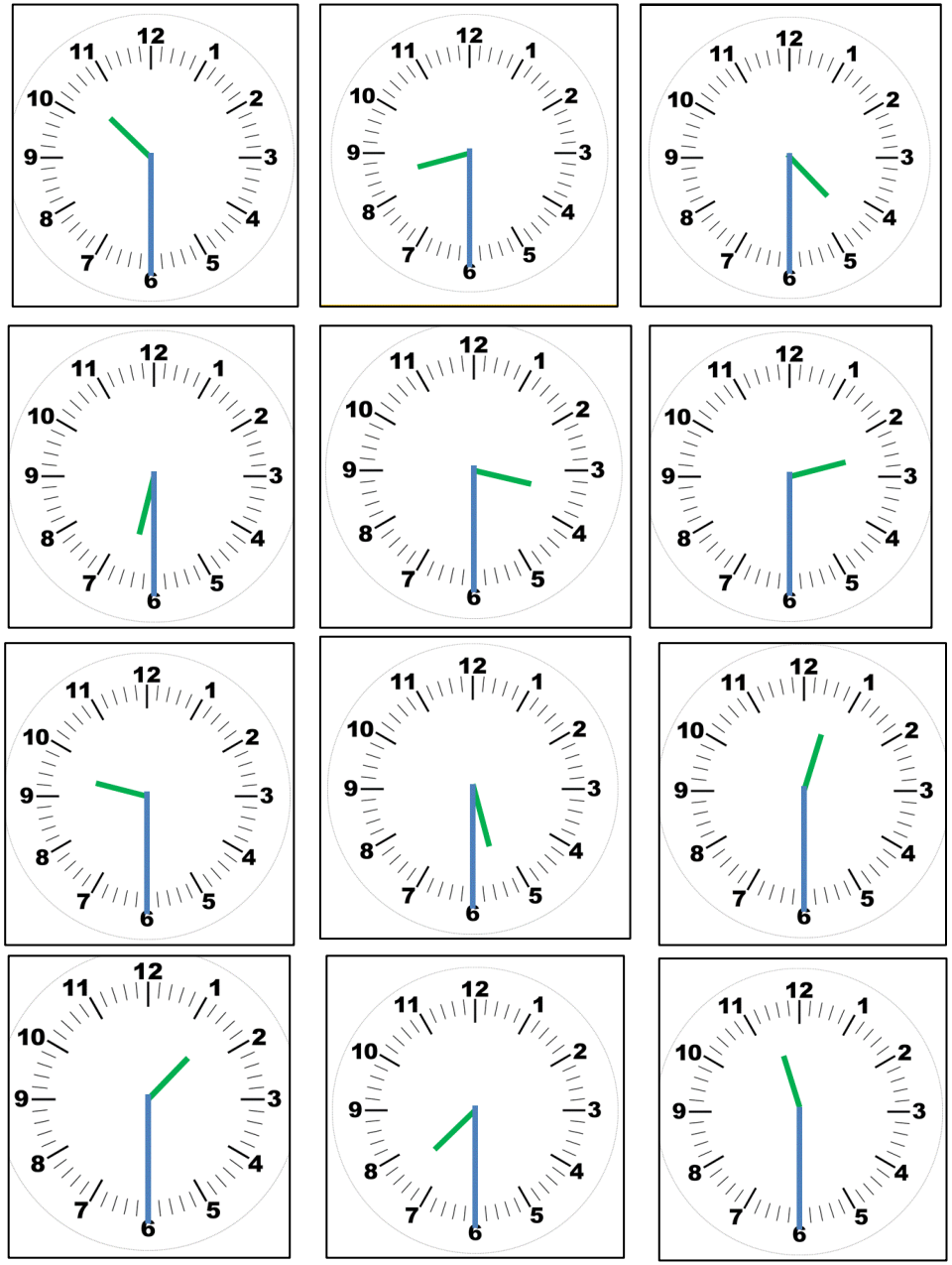

Can you match the clocks with the correct time?

half past 2

half past 9

half past 12

half past 3

half past 7

half past 6

half past 4

half past 10

half past 11

half past 5

half past 1

half past 8

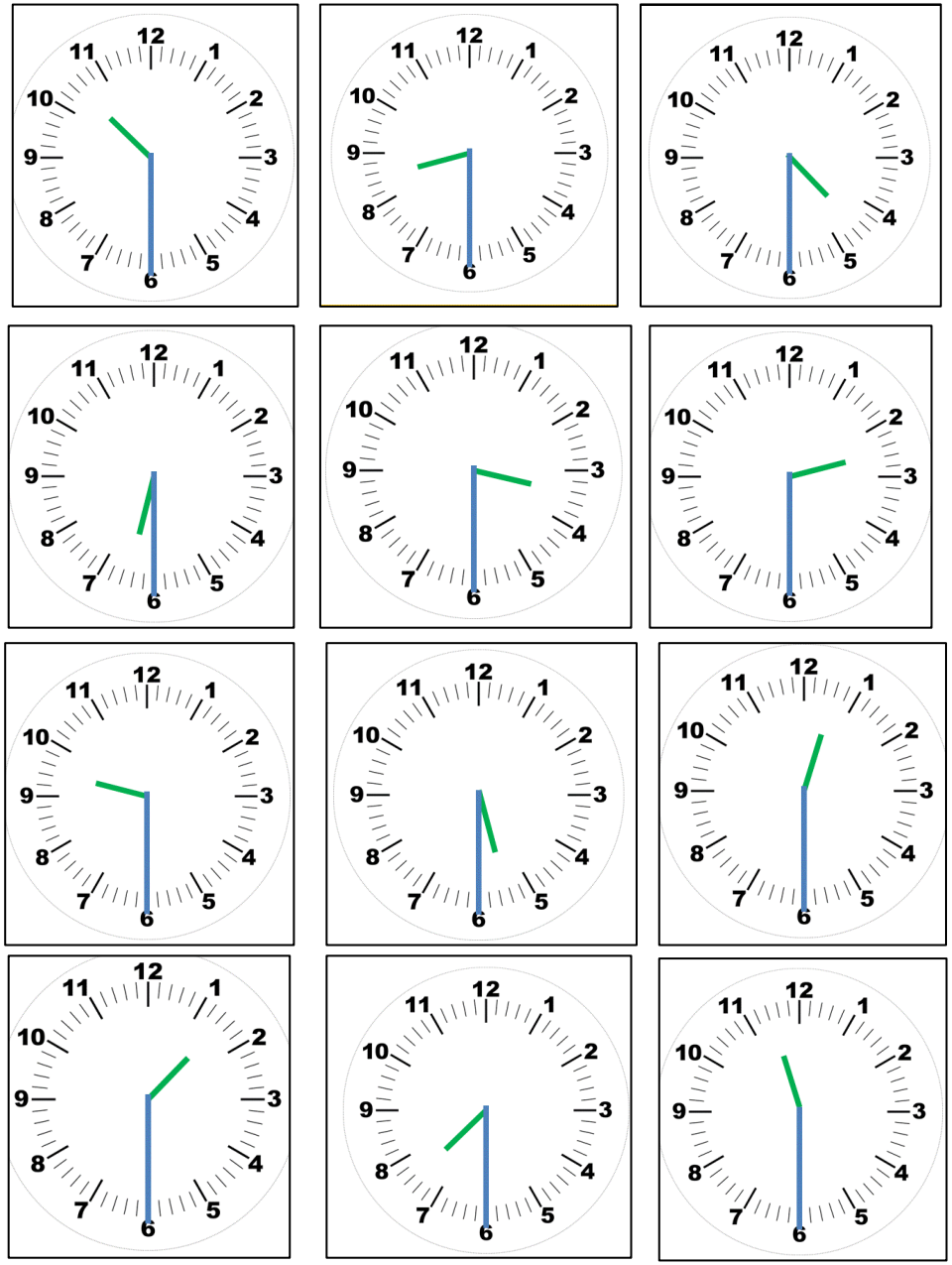

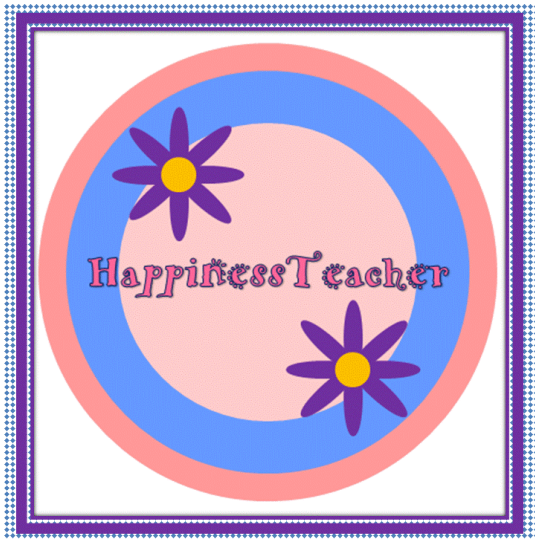

Can you match the clocks with the correct time and fill in any missing times?

half past 2

half past _

half past 12

half past 3

half past 7

half past _

half past _

half past 10

half past 11

half past 5

half past _

half past 8

https://www.tes.com/resources/search/?q=happinessteacher