1) a) The net of a 3D shape is what the shape looks like if it is opened out flat. or A net can be folded up to make a 3D shape.

b)

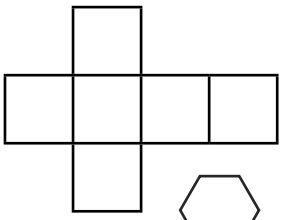

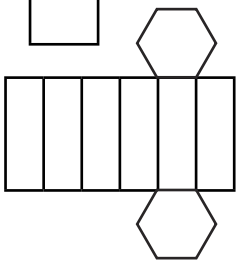

cube

rectangular based pyramid

hexagonal prism

tetrahedron

2) a) Triangular prism

b) 5
3 rectangles and 2 triangles

3) Tetrahedron

4) B

1)

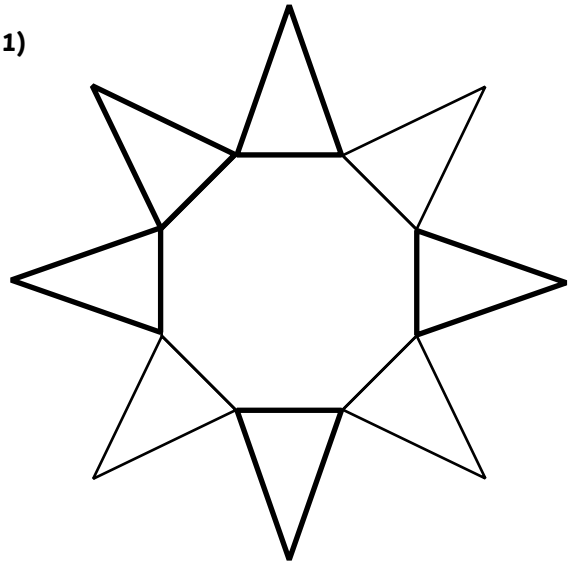

2)

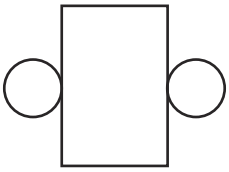

Hamed is incorrect. The soup can is a cylinder. The curved face can be flattened out into a rectangle. Without the tabs, the net would look like this:

3)

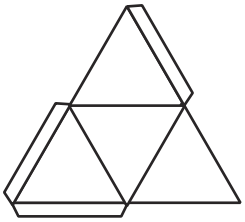

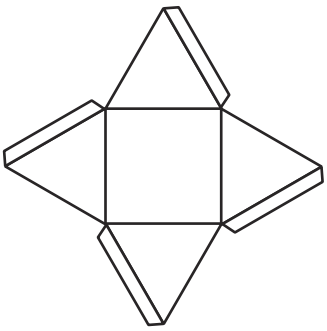

Tariq is incorrect. With the shapes provided, it is possible to draw a net of a tetrahedron or a square-based pyramid.

1) Various answers could include cube, cuboid, rectangular and square-based pyramid, hexagonal/pentagonal/octagonal prisms.

2) Various answers could include: cuboid, rectangular based pyramid, hexagonal/pentagonal/octagonal prisms.

3)

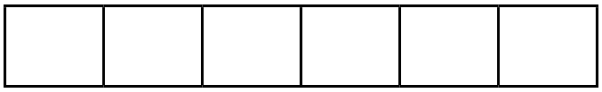

Alyx is correct. For example, if a net with 6 squares was drawn in this way, it would not produce a cube when formed:

4)

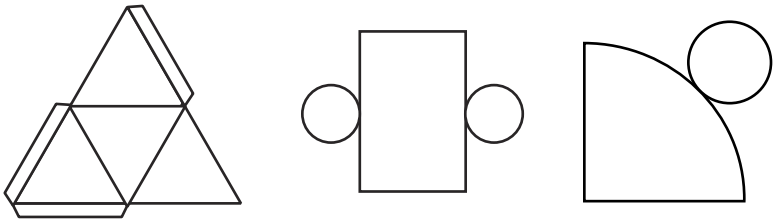

There are a variety of possible answers, including: